EYFS

Remote Learning Pack

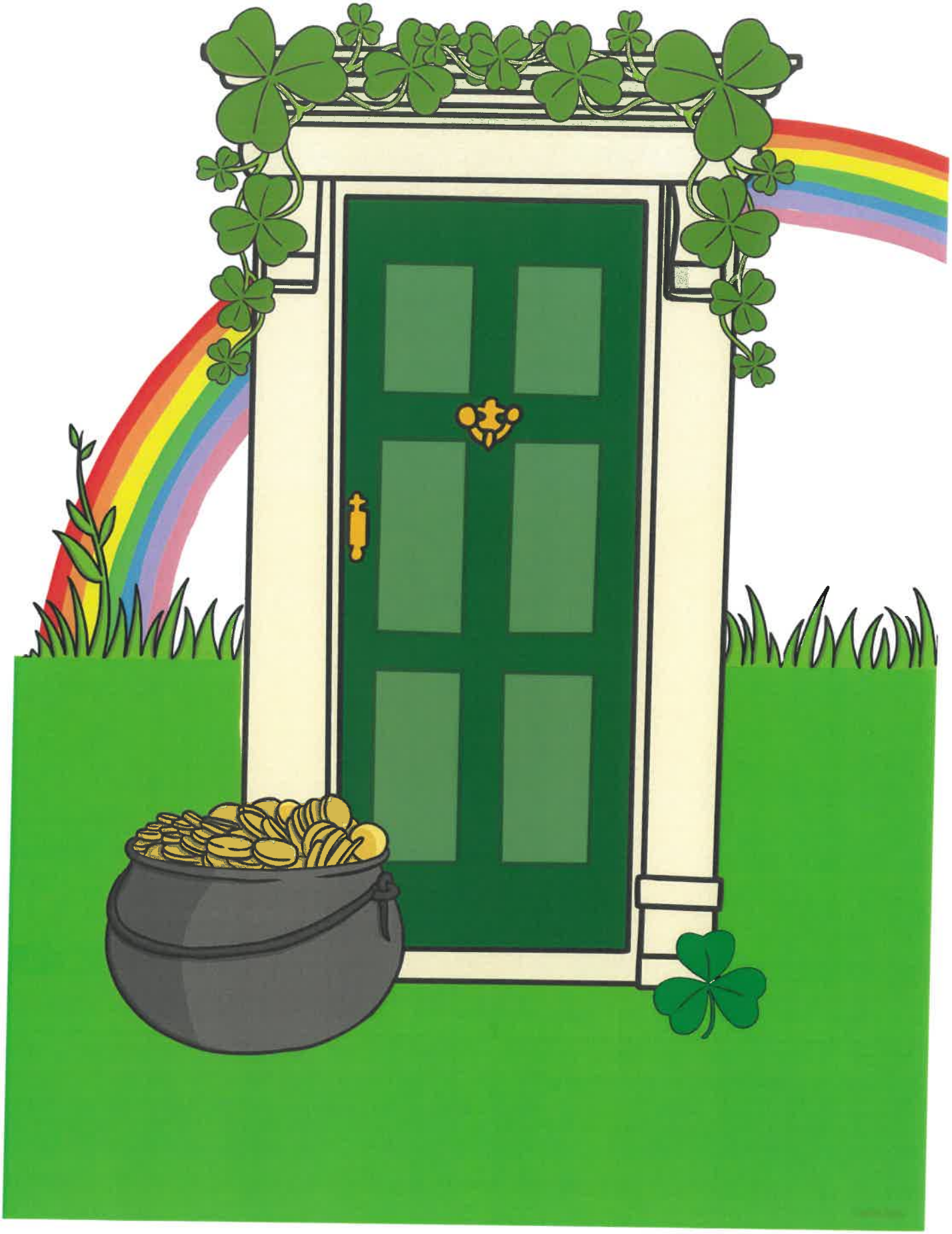

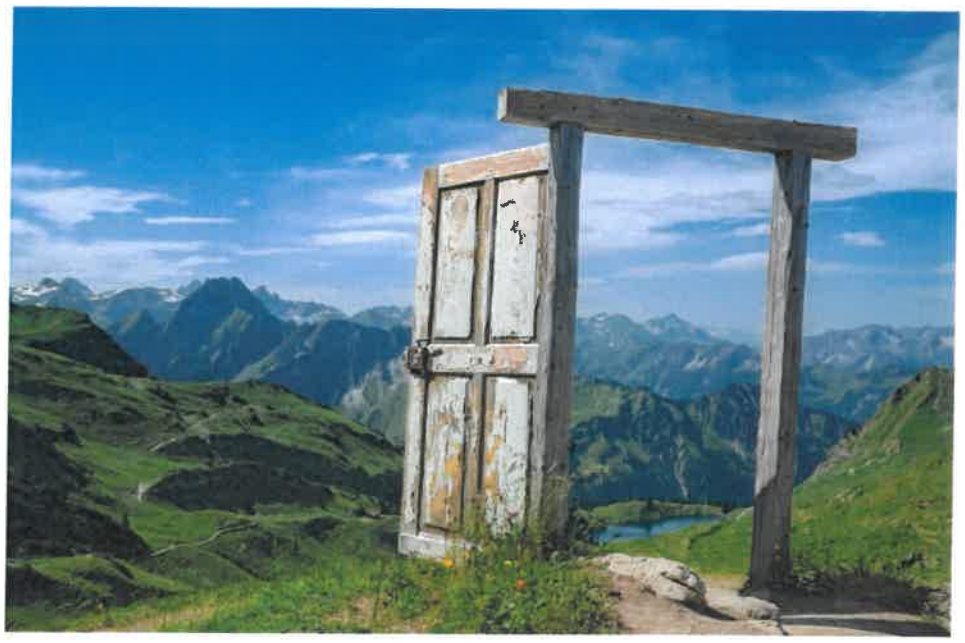

Can you write a description of this door? Where might it lead to?

More or Less?

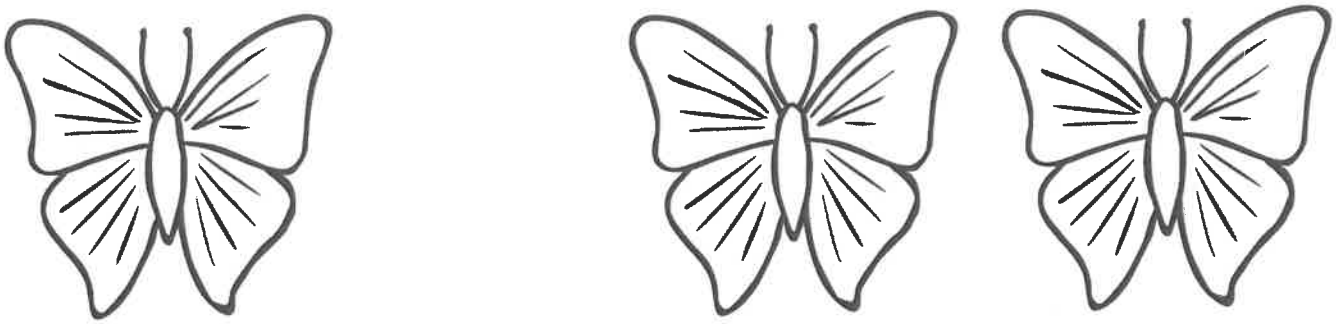

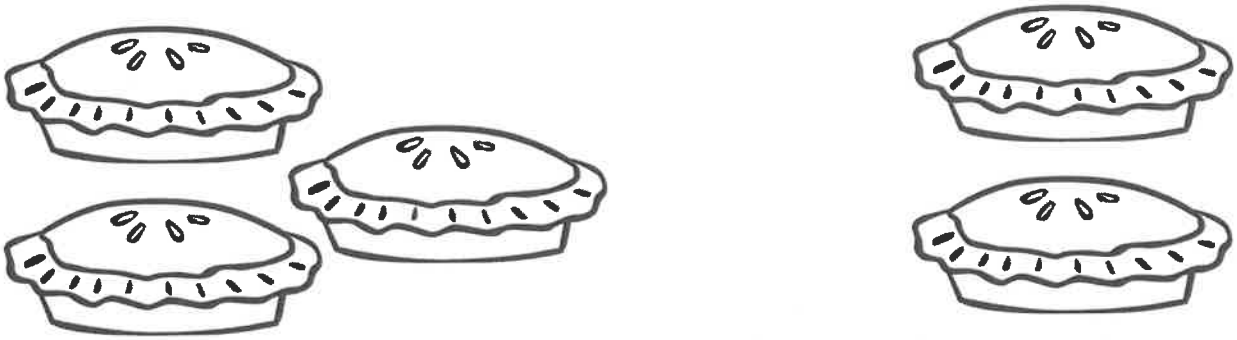

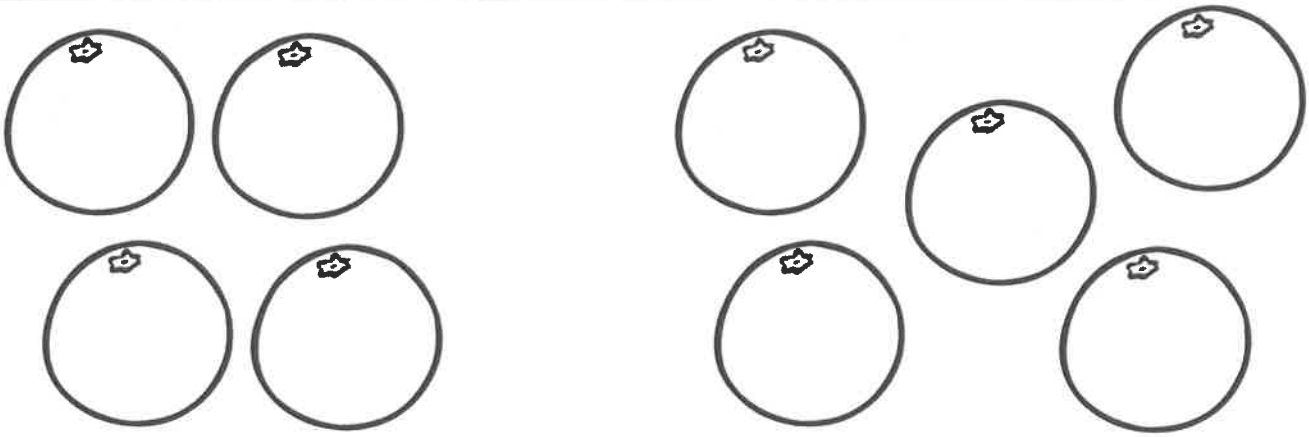

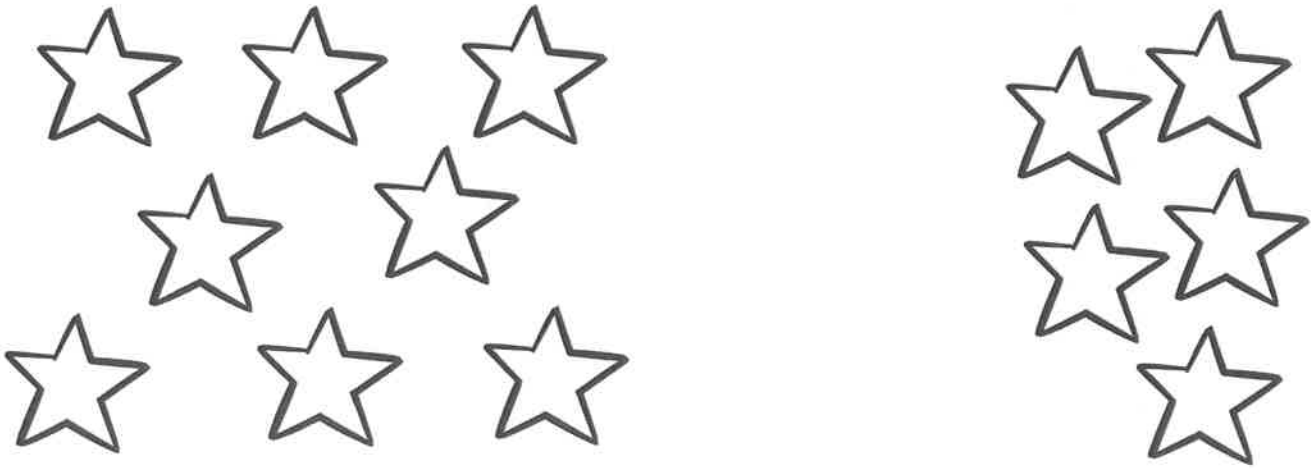

In each section, colour in the group that has more.

More or Less?

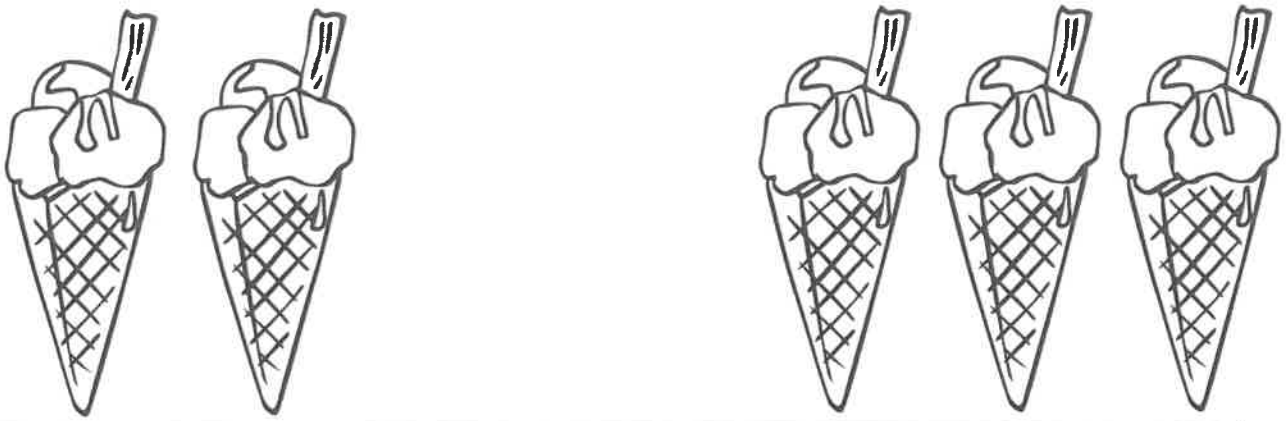

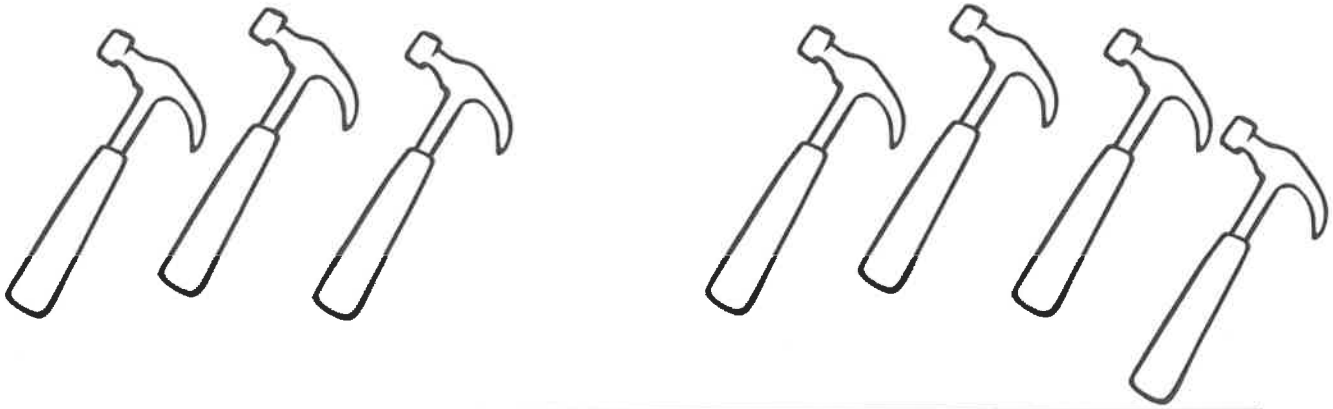

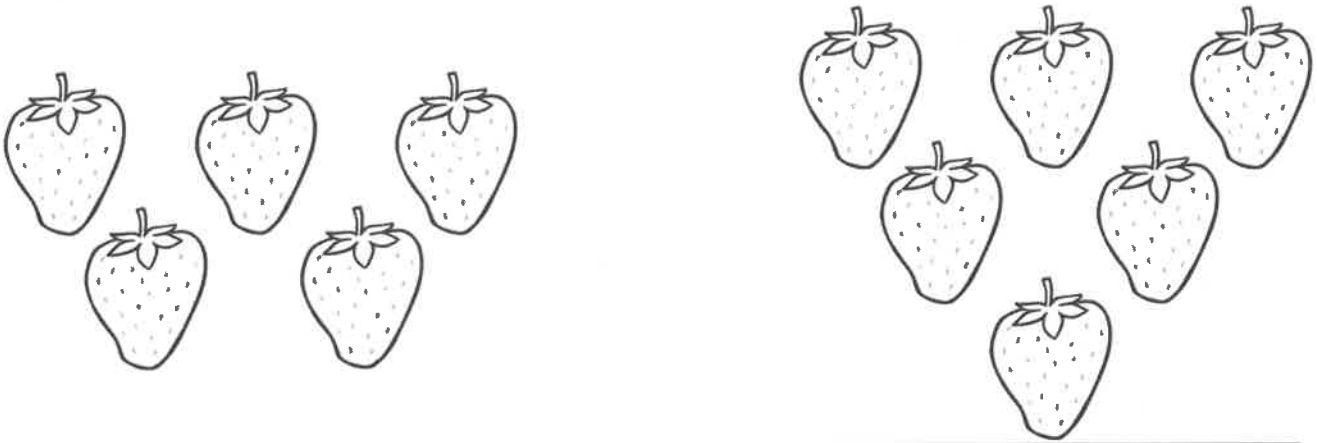

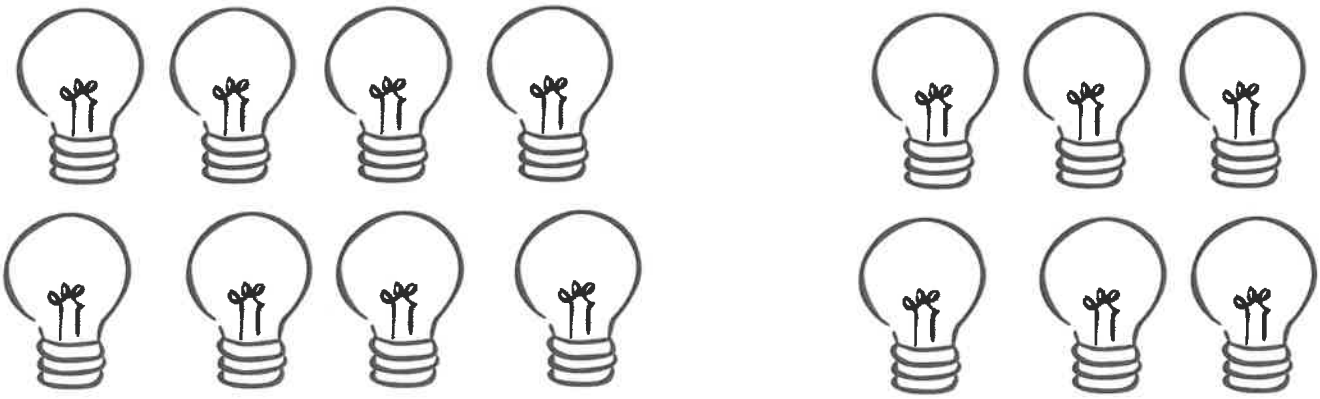

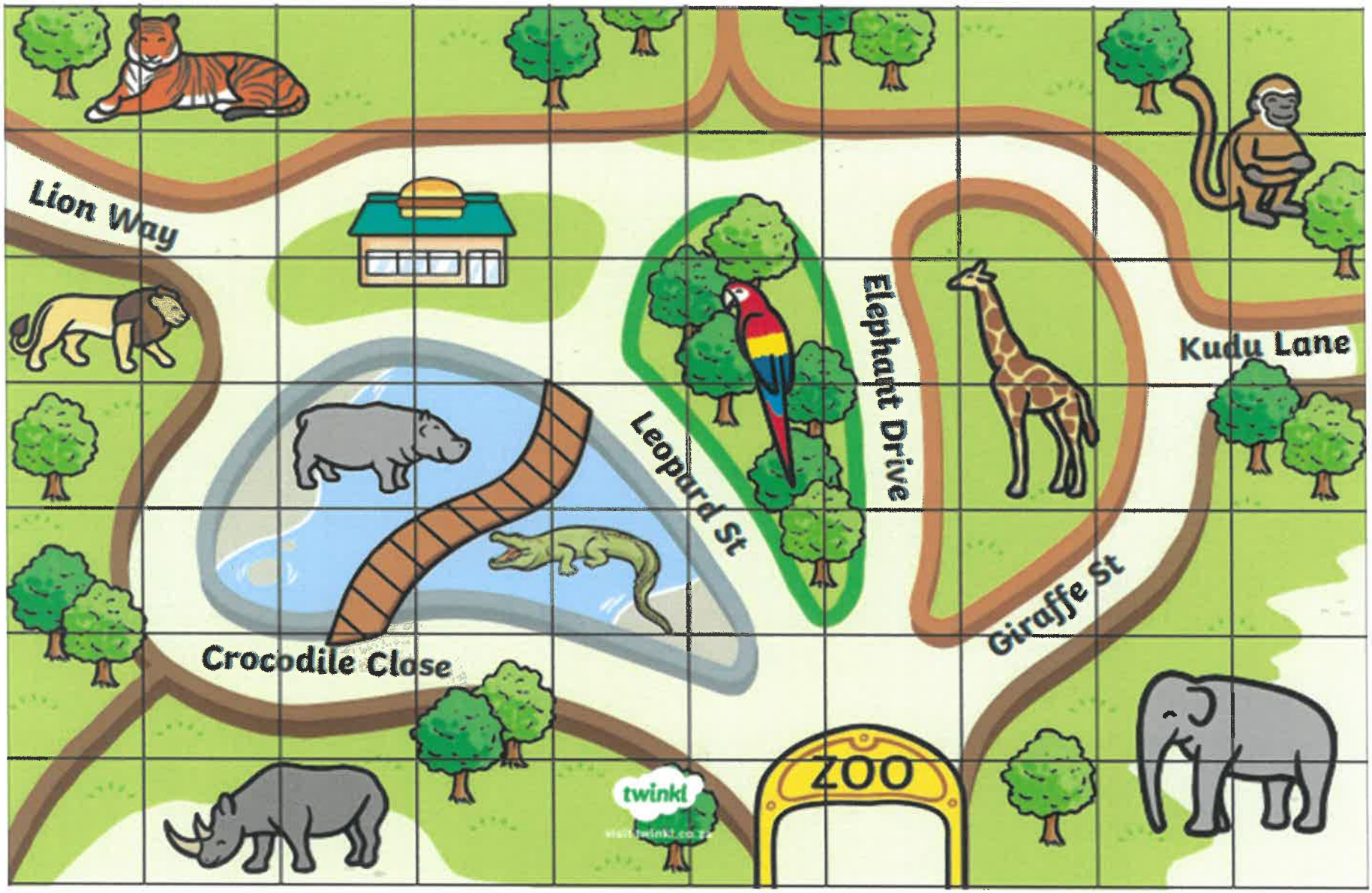

In each section, colour in the group that has <u>less.</u>

Lion Way
Elephant Drive
Kudu Lane
Leopard St
Giraffe St
Crocodile Close
ZOO
twinkl

Pirates Writing Activity

Write a sentence about each of the pirate pictures.
Use the boxes at the top to help you.

eyepatch 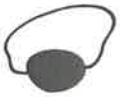

sea 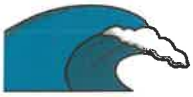

flag 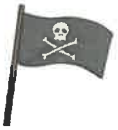

parrot 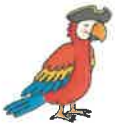

beard 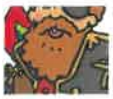

sword 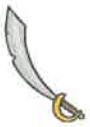

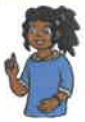
sound it out

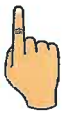
finger spaces

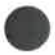
full stop

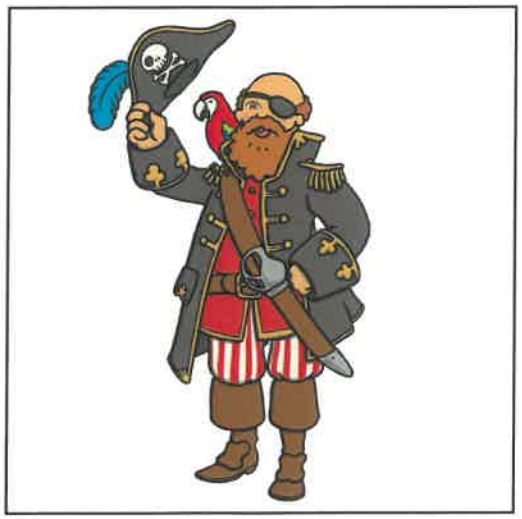

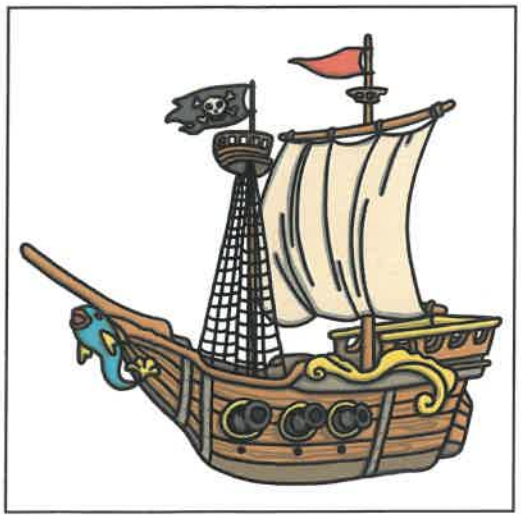

L.O. I can make comparisons by lining up items to compare them directly or by counting each set carefully and comparing their position in the counting order.
L.O. I can understand that when making comparisons, a set can have more items, fewer items or the same items as another set.

Making comparison- more items, fewer items, same items.

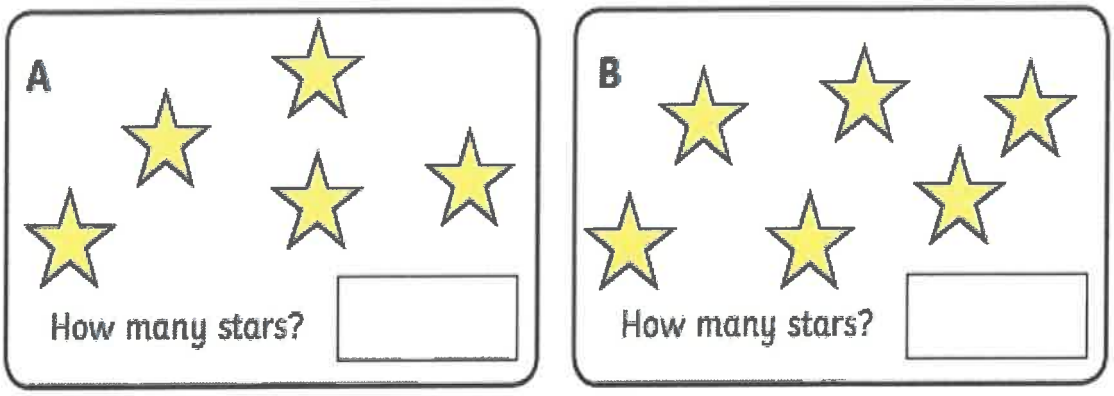

Which group has more stars?

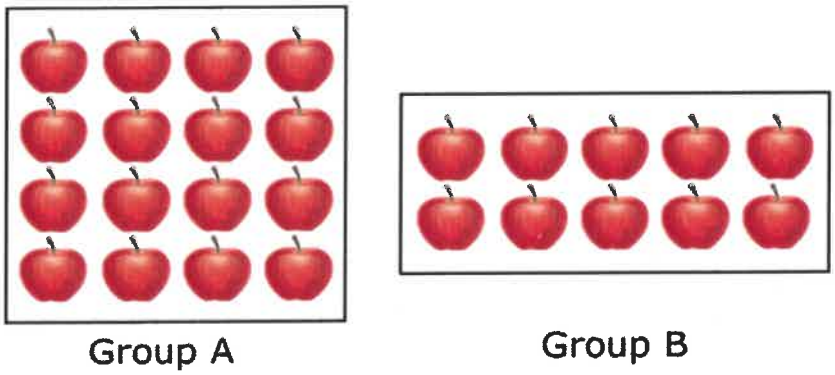

Which group has less?

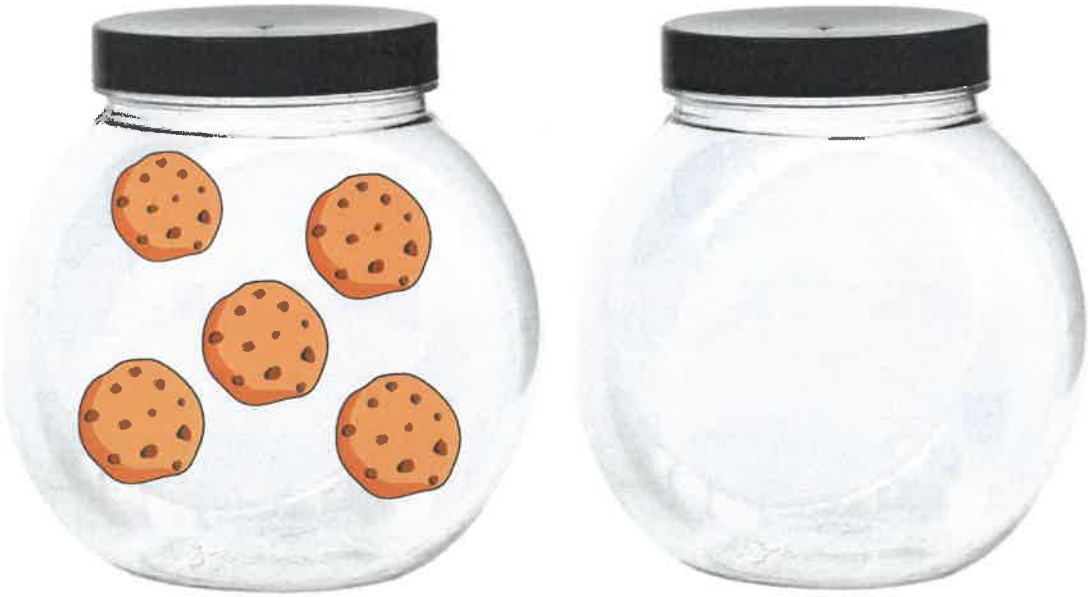

Max has 5 cookies in his jar. Jim wants the same amount. How many does he need to have the same amount of cookies?

Tricky Words Roll and Read

⚀	he	you	me	my	be
⚁	she	they	be	her	me
⚂	we	all	was	are	you
⚃	me	are	he	all	we
⚄	be	my	she	they	are
⚅	was	her	we	you	she

twinkl visit twinkl.com

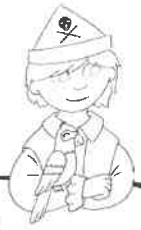

If I were a pirate...

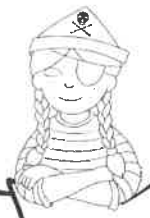

Pirates Writing Activity

Write a sentence about the pirate picture.
Use the boxes at the top to help you.

treasure chest 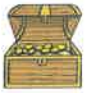

pirate ship 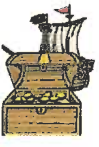

pirate 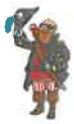

parrot 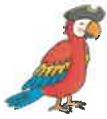

treasure map 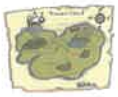

island 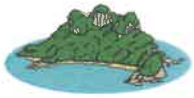

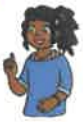

sound it out

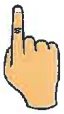

finger spaces

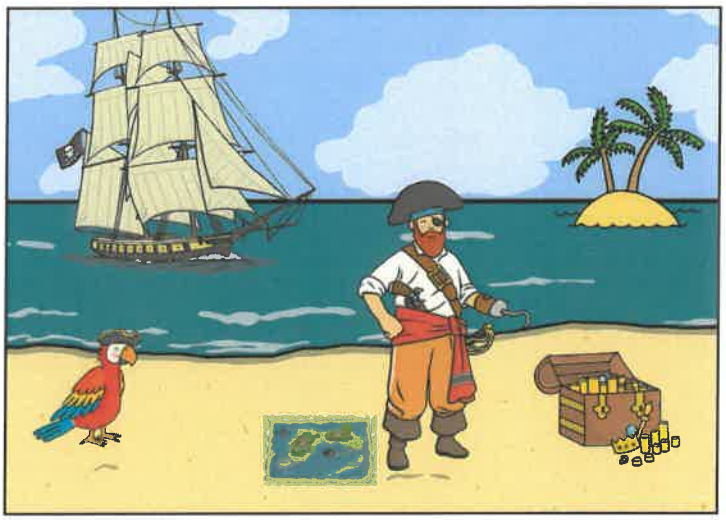

full stop

Under The Sea Addition

Count the pictures and write down the answers in the circles.

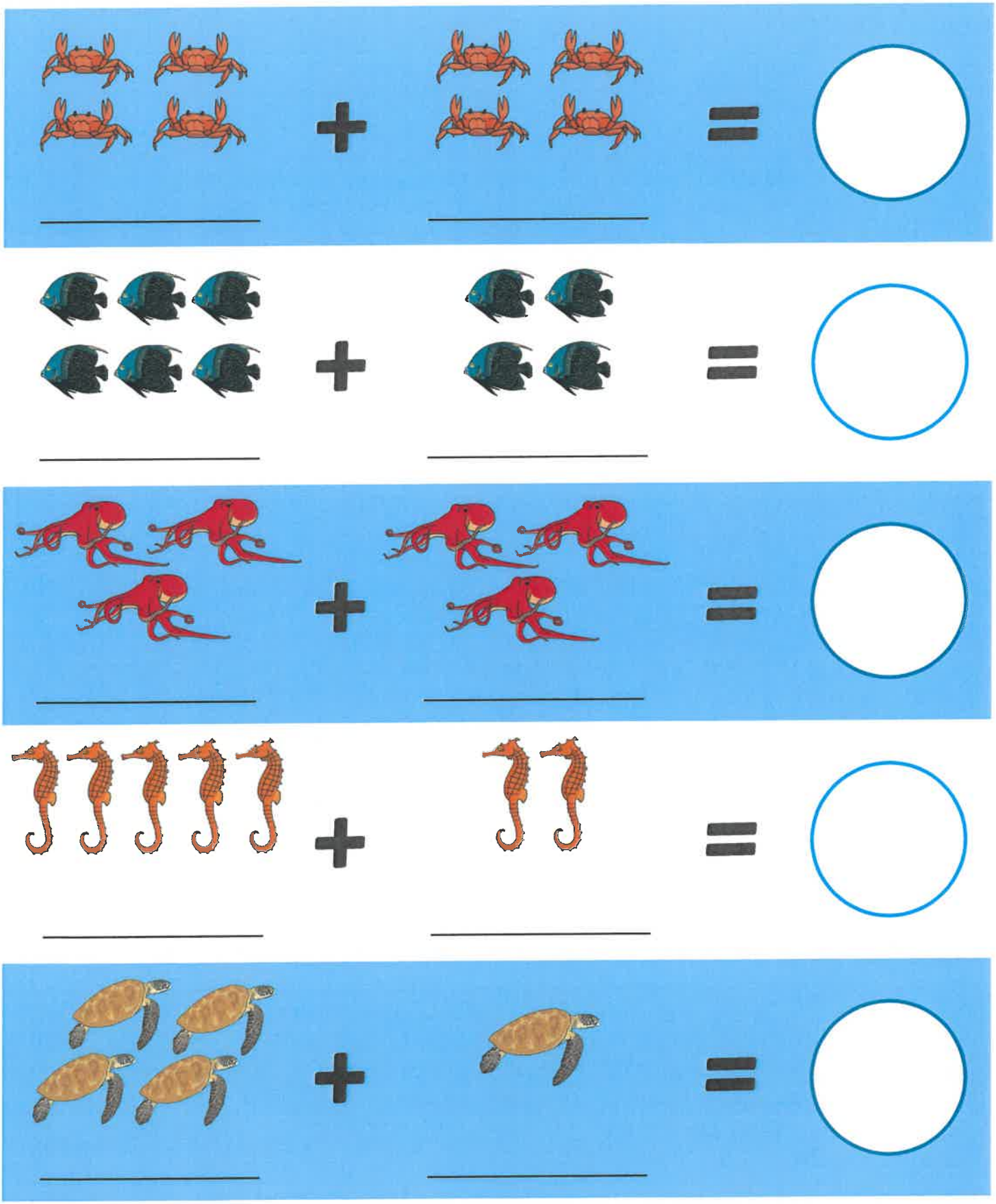

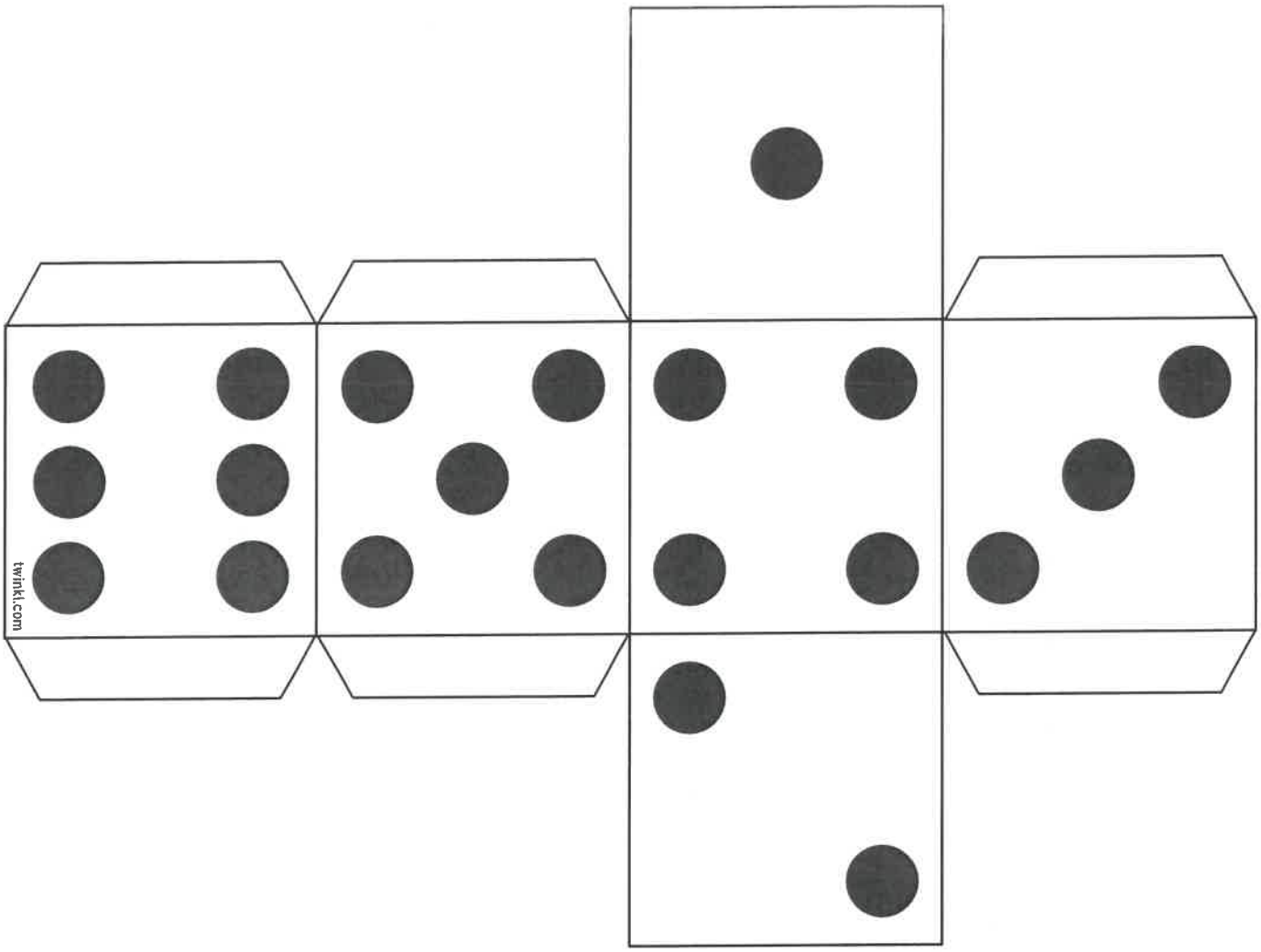
twinkl.com

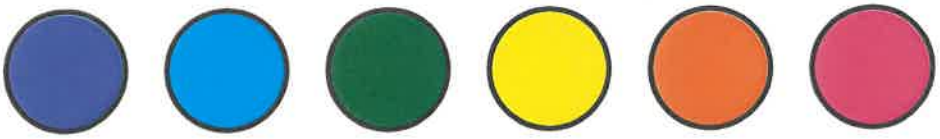

Snakes and Ladders

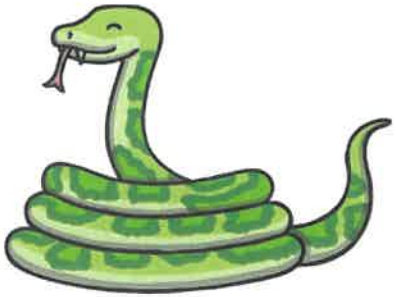

You will need...

- The Snakes and Ladders Board Game board
- A dice
- A counter per player

How to play...

1. Players take it in turns to roll the dice. The player with the highest number goes first, the person with the second highest goes second and so on.
2. The player moves the counter the number of spaces shown on the dice, then solves the sum. If they answer correctly, they stay there. If not, they move back to the square they came from.
3. If a player lands on a snake's head, the player's counter slides down to the square at the snake's tail.
4. If a player lands on the bottom of a ladder, the player's counter climbs up to the square at the top of the ladder.
5. The first player to reach 25 is the winner!

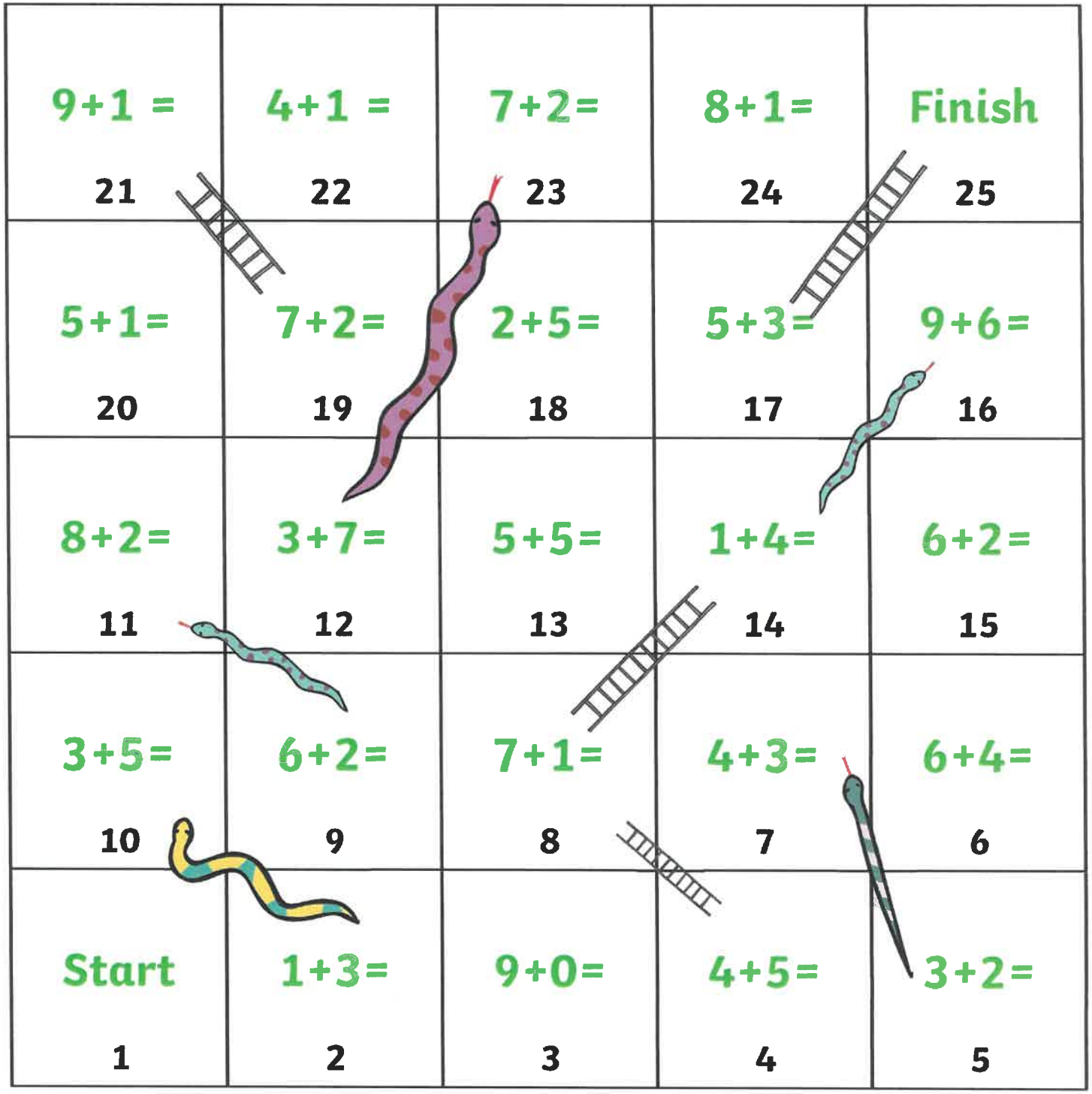

9+1 = 21	4+1 = 22	7+2= 23	8+1= 24	Finish 25
5+1= 20	7+2= 19	2+5= 18	5+3= 17	9+6= 16
8+2= 11	3+7= 12	5+5= 13	1+4= 14	6+2= 15
3+5= 10	6+2= 9	7+1= 8	4+3= 7	6+4= 6
Start 1	1+3= 2	9+0= 3	4+5= 4	3+2= 5

twinkl visit twinkl.com

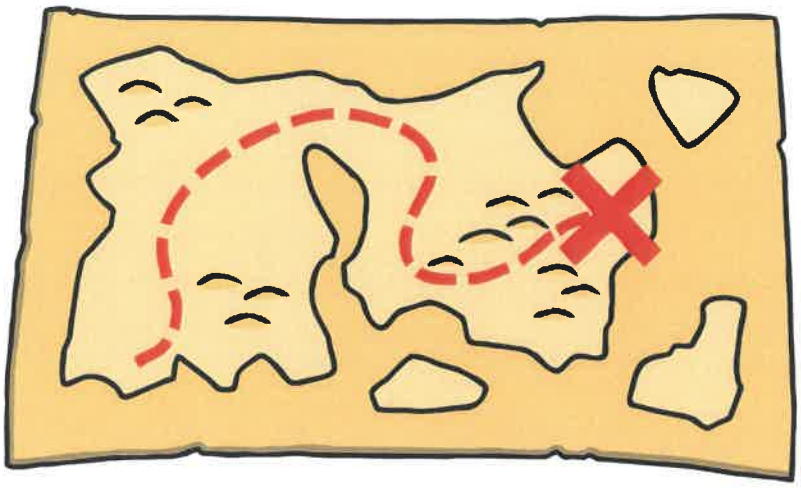

twinkl.com

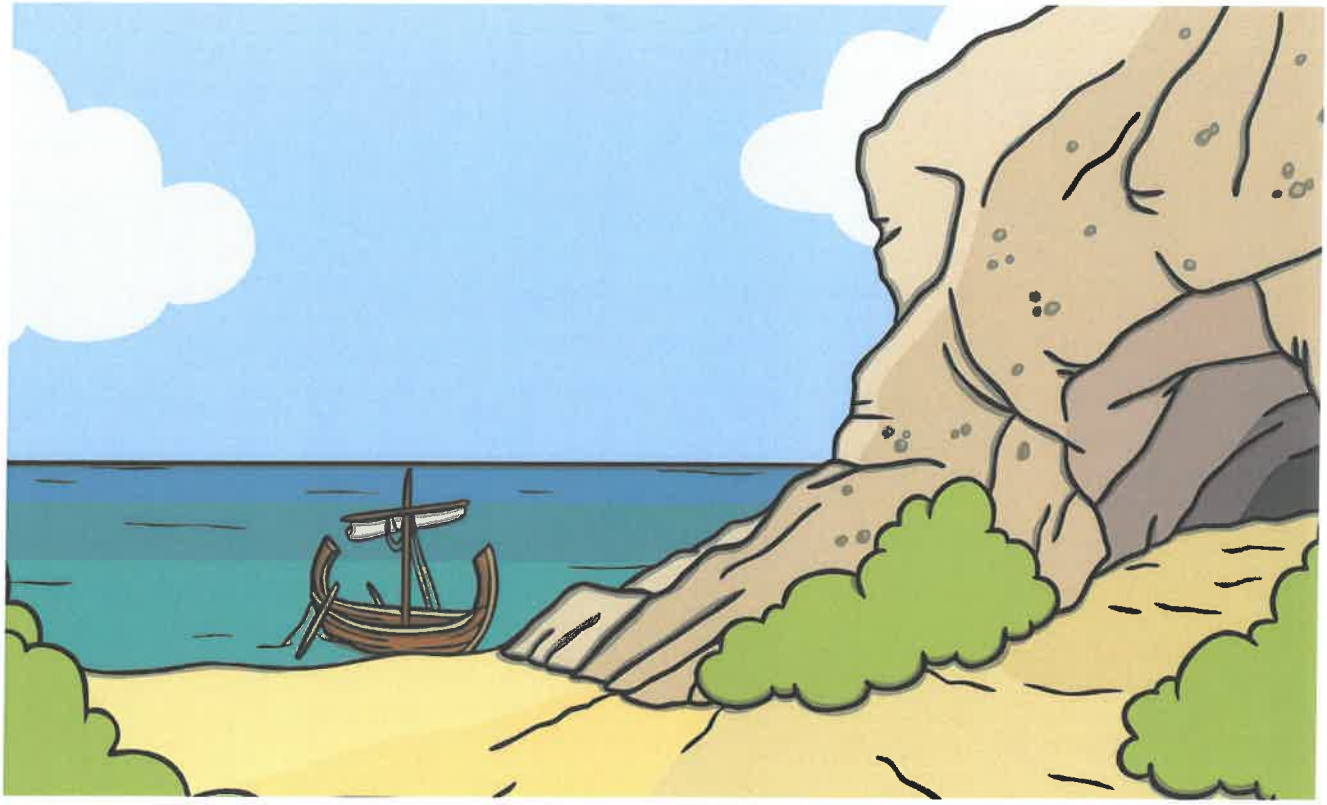

twinkl.com

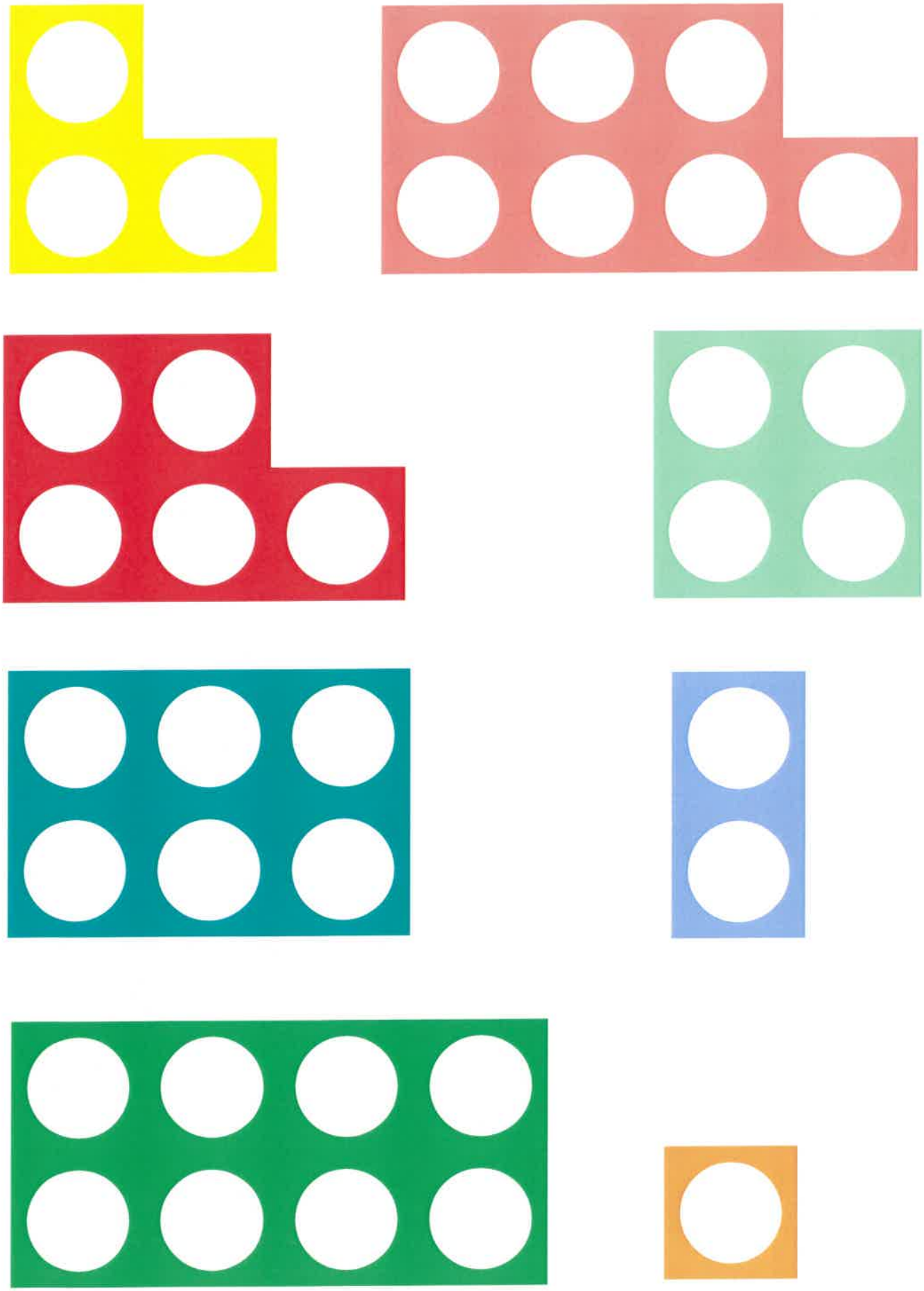

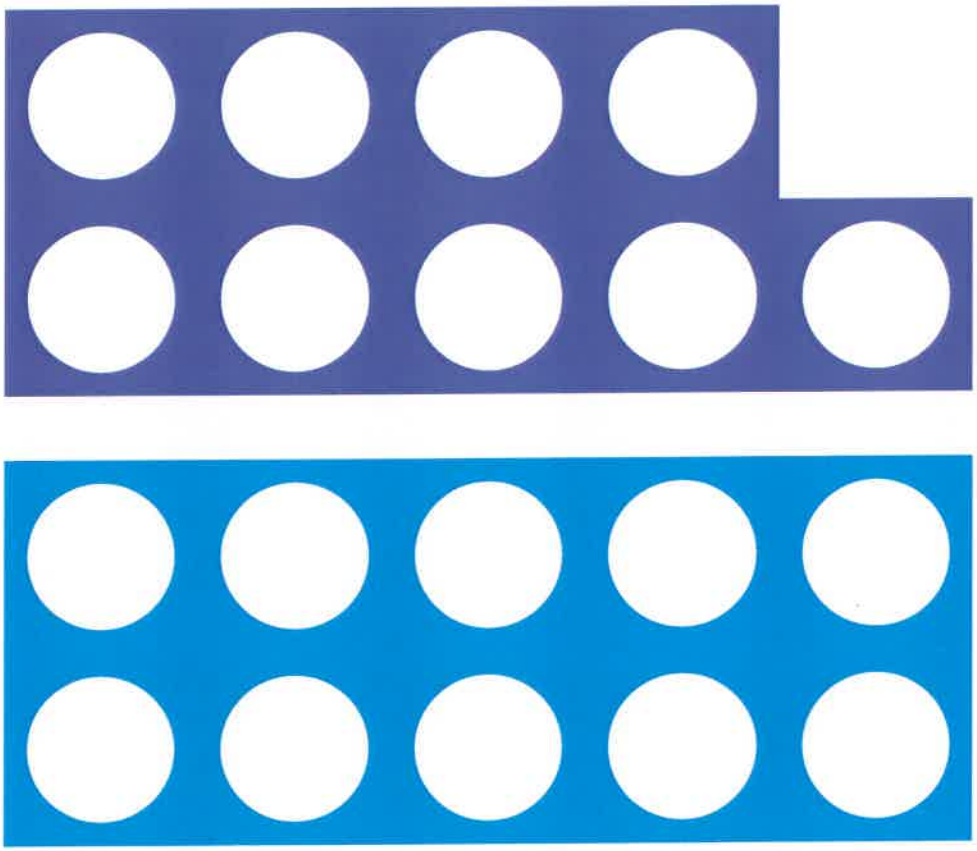

Pirates Phase 3 Tricky Words

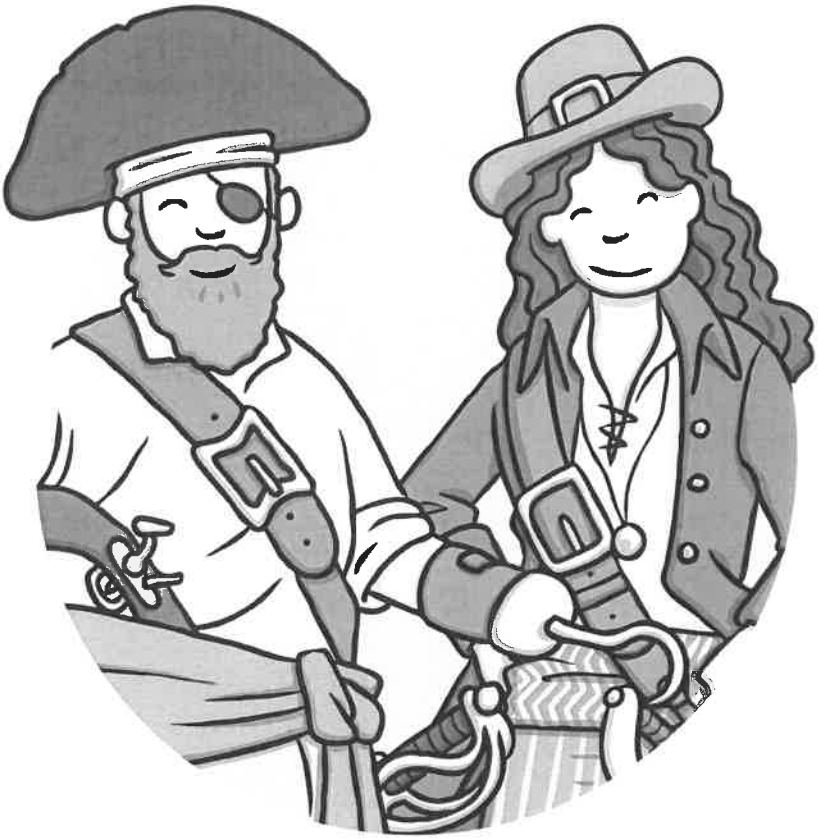

Activity Booklet

twinkl

Pirate Parrot Tricky Word Colouring

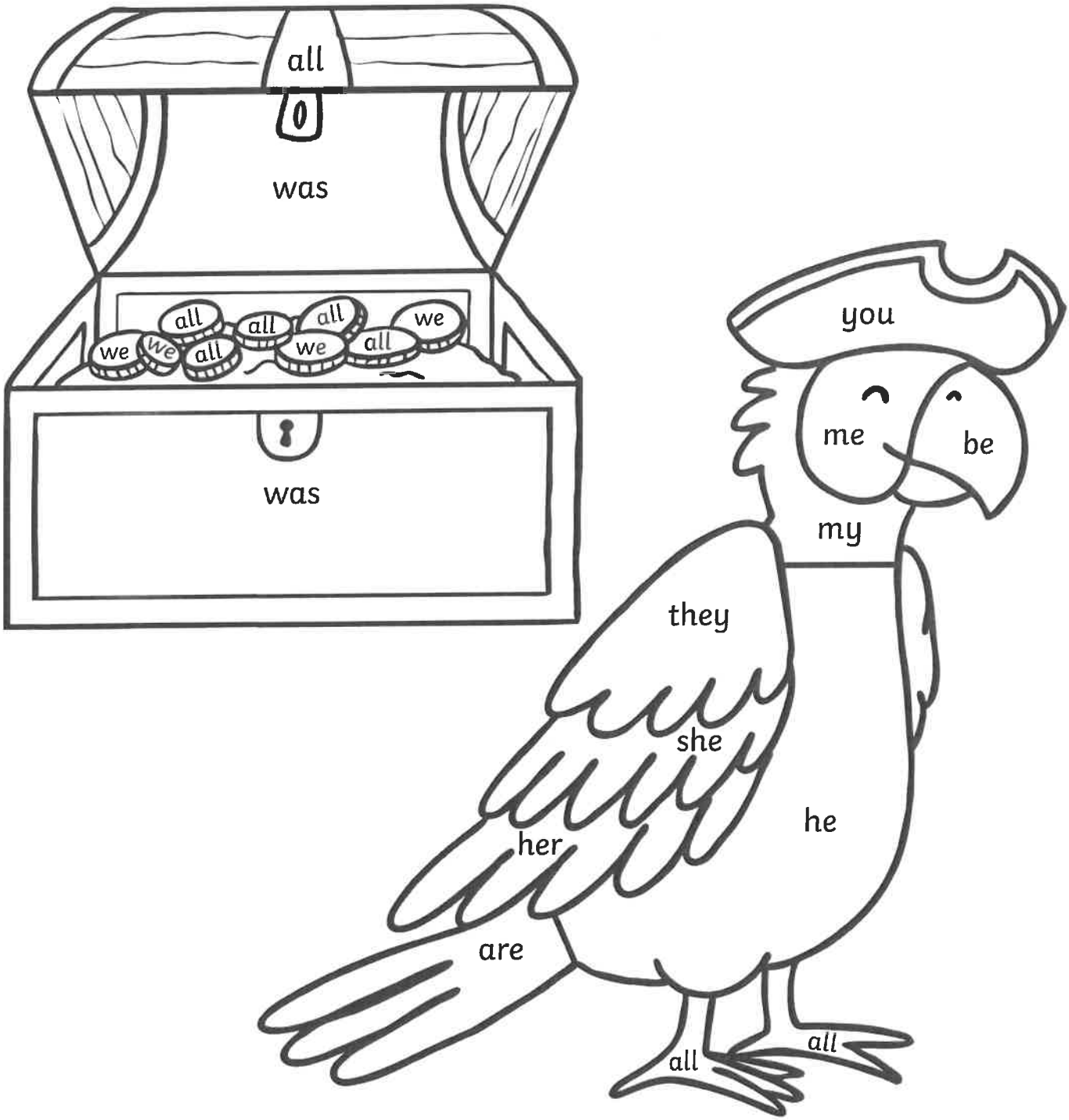

Carefully, read the tricky words. Then, colour the picture using the clues.

he = red she = blue we = me = green be = you = black

are = purple her = was = brown all = grey

they = dark green my = dark blue

Pirate Treasure Writing Tricky Words

Write the tricky words to help the pirates reach the treasure!

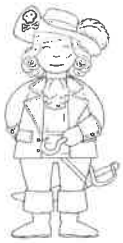

he

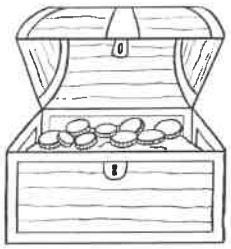

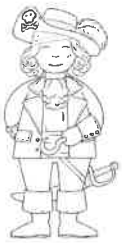

she

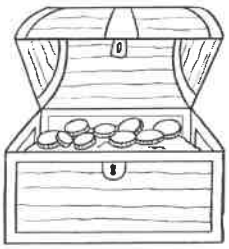

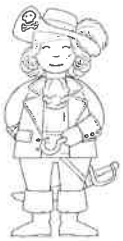

we

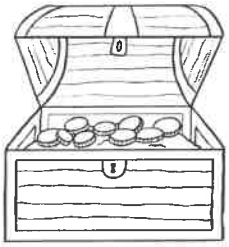

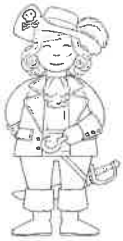

me

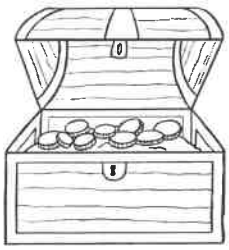

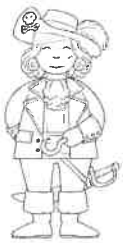

be

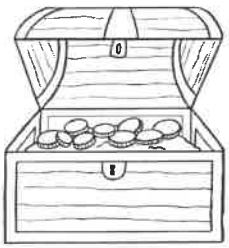

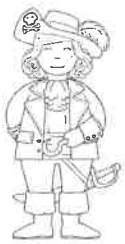

you

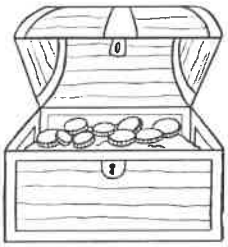

Pirate Treasure Tricky Word Matching

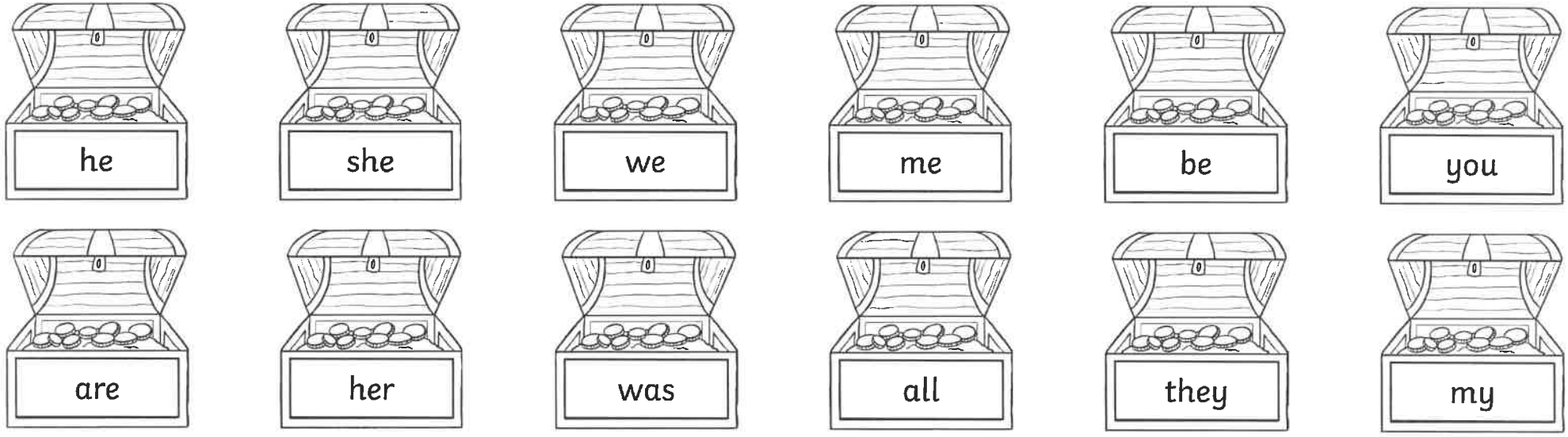

Draw lines to match the same tricky words together.

he

we

she

be

me

you

her

was

are

all

my

they

Pirate Ship Tricky Word Writing

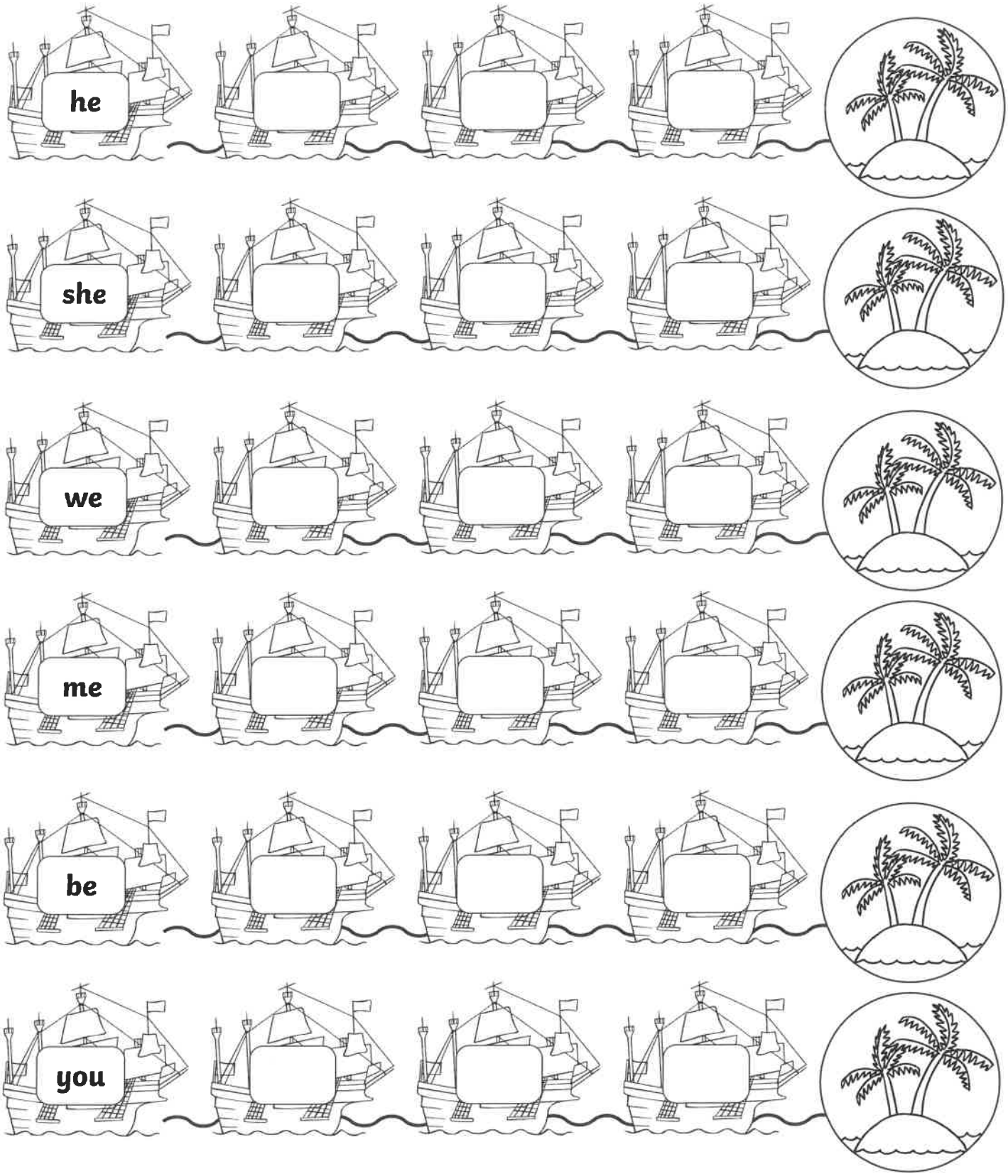

Copy the tricky words on to the pirate ships to reach the island.

Pirate Treasure Read and Colour Tricky Words

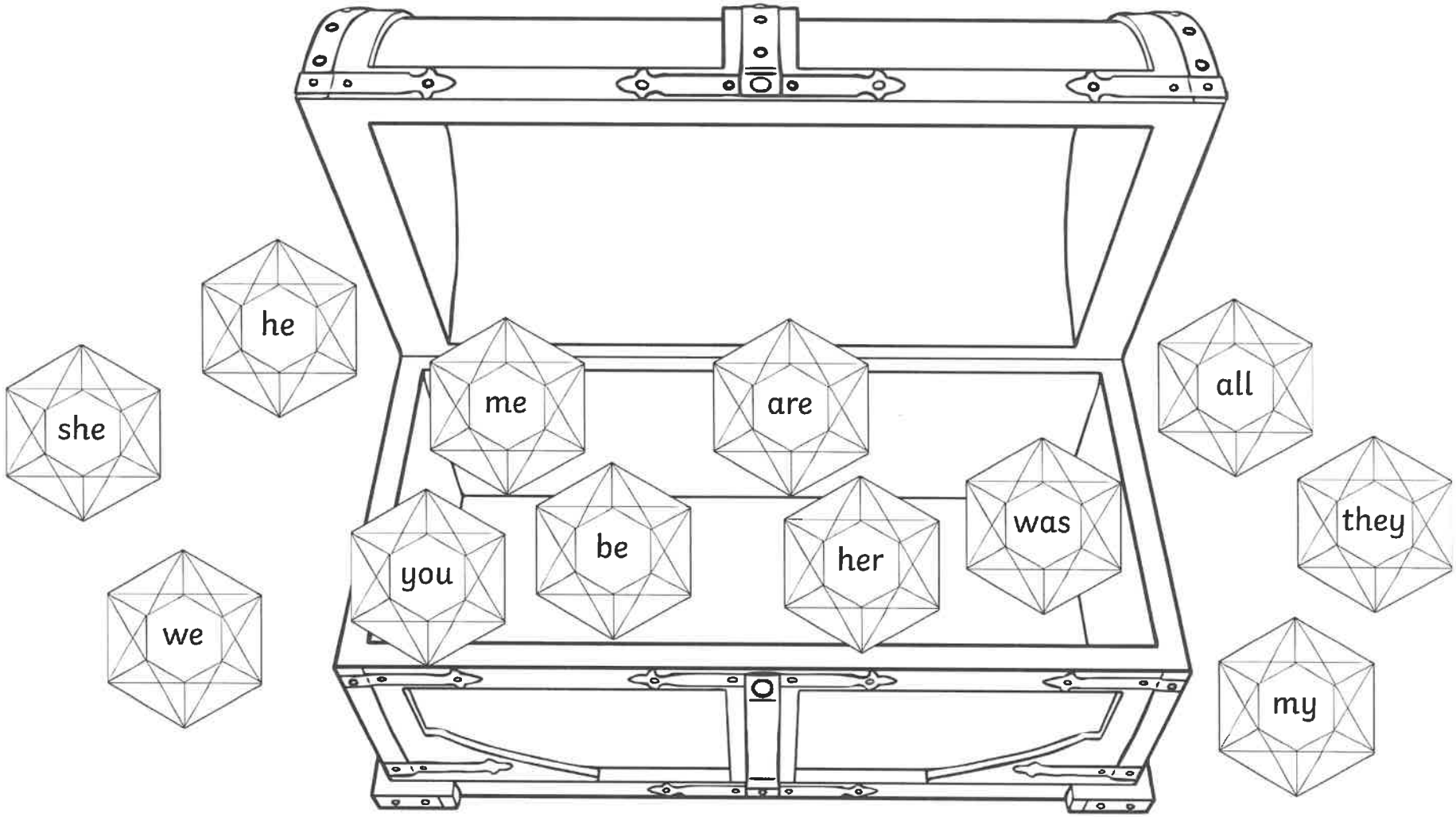

Read the tricky words and then colour the gems.

Pirate Treasure Find and Read

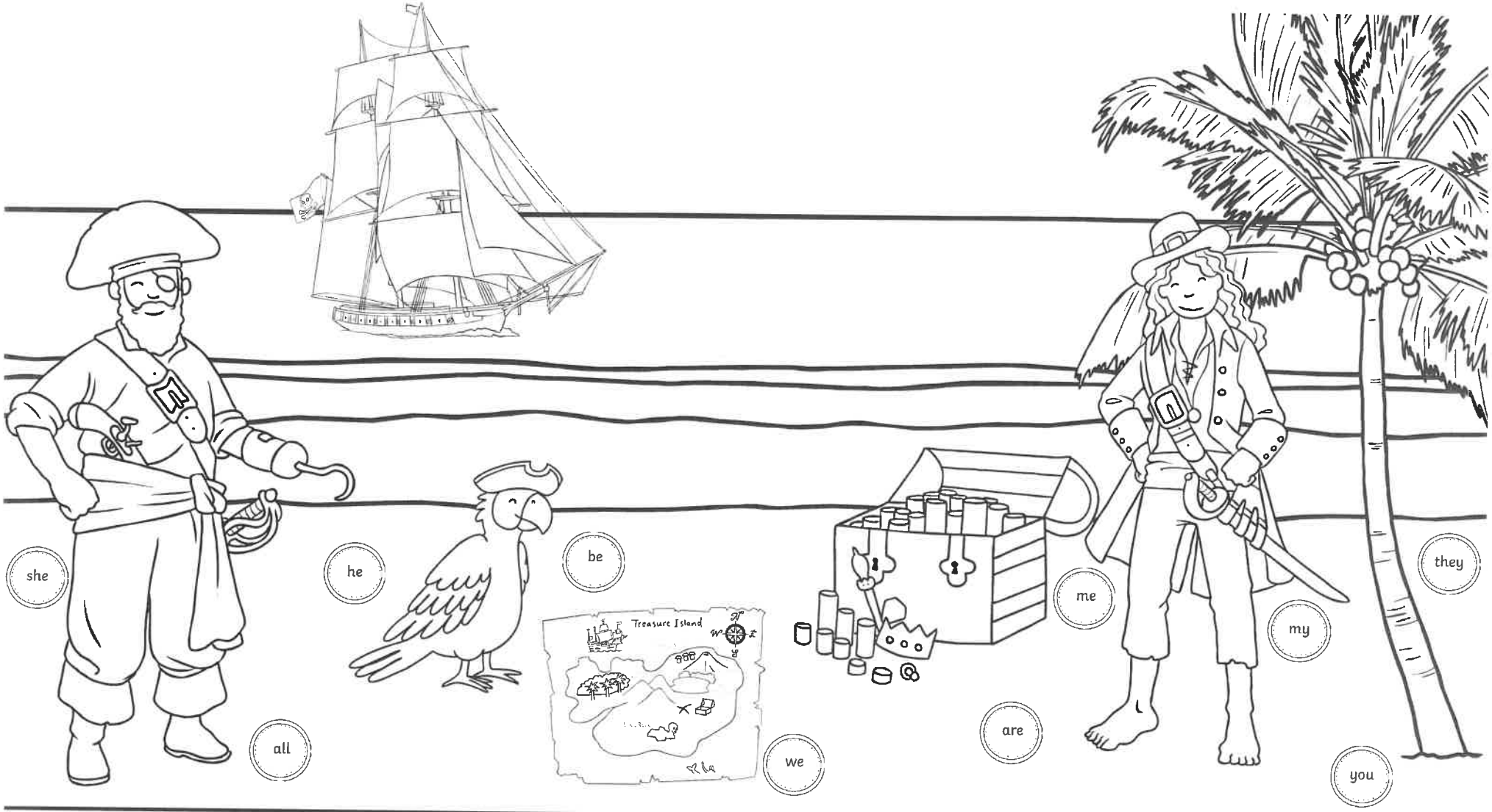

Use a magnifying glass to find six pirate coins hidden around the picture. What tricky words are on the coins?